Name_____ Date_____

Extension 9.5 Practice

For use after Extension 9.5

Describe the intersection of the plane and the solid.

1. 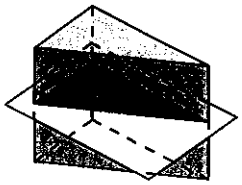

2. 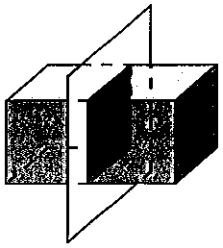

3. 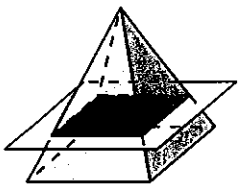

4. 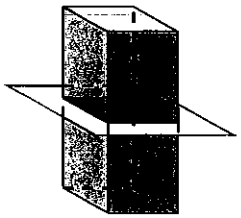

Describe the shape that is formed by the cut made in the food shown.

5. 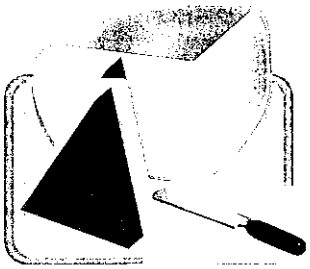

6. 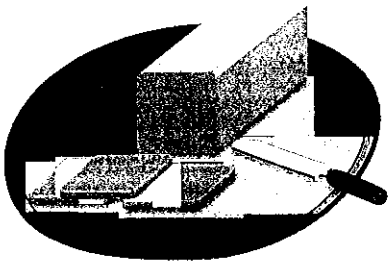

Copyright © Big Ideas Learning, LLC
All rights reserved.

Name _____ Date _____

Extension 9.5 **Practice** (continued)

Describe the intersection of the plane and the solid.

7.

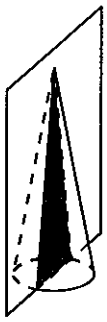

8.

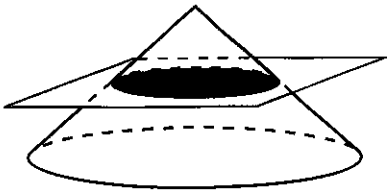

9.

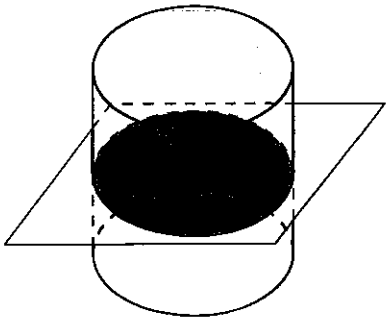

10.

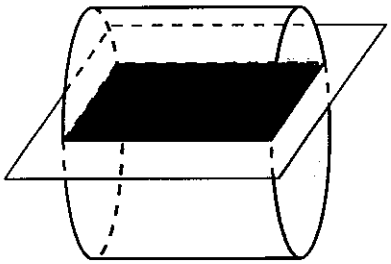

Describe the shape that is formed by the cut made in the food shown.

11.

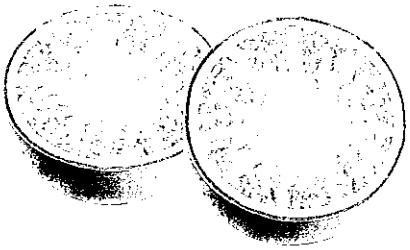

12.

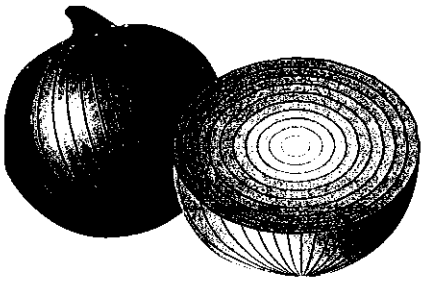

Copyright © Big Ideas Learning, LLC
All rights reserved.